Homework Assignment #5—Rhythm II
Due Friday, February 18th

Name: _____

1.

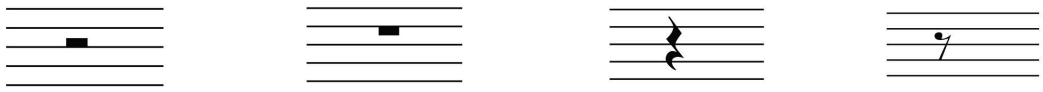

Identify each of these types of rests by name (e.g., "quarter rest"). Also indicate how many beats they are each worth within 4/4 time signature.

_____ _____ _____ _____

2.

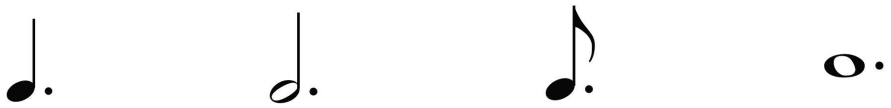

How many 8th notes are contained within each of these dotted rhythms?

_____ _____ _____ _____

3.

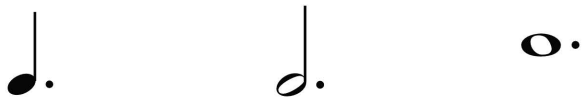

How many quarter notes are contained within each of these dotted rhythms?

_____ _____ _____

4.

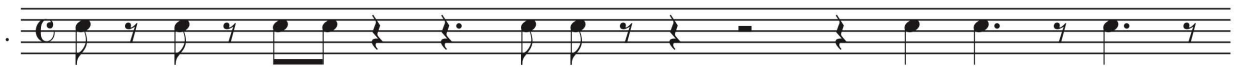

Insert barlines to create complete measures in 4/4 meter.

5.

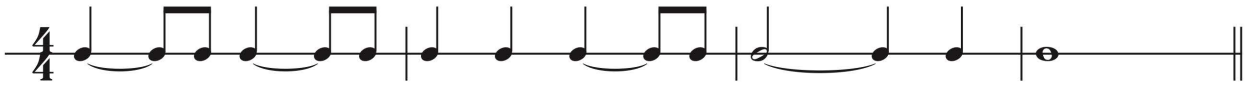

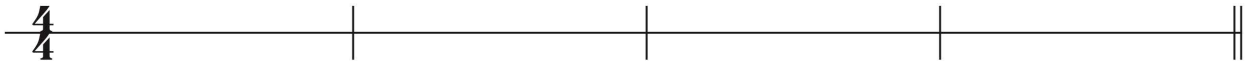

Rewrite this rhythm using dots instead of ties.

6.

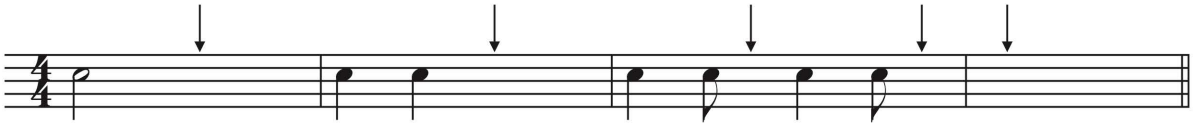

Most of the measures in this rhythm are not complete. Add rests to finish these measures within 4/4 meter.

7.

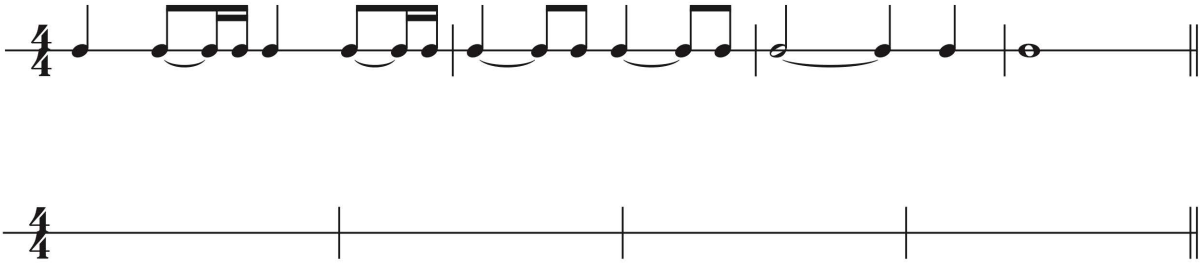

Rewrite this rhythm using dots instead of ties.

8.

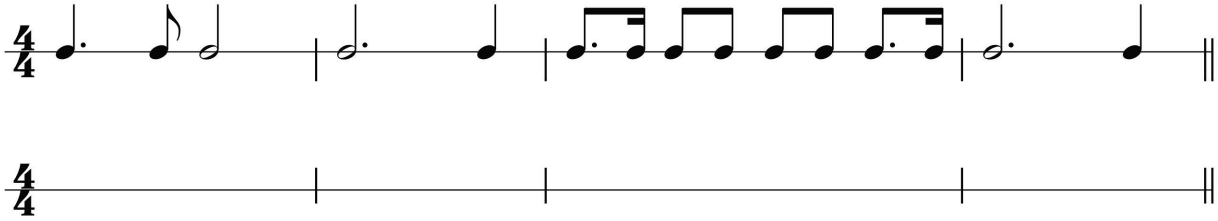

Rewrite this rhythm using ties instead of dots.

9.

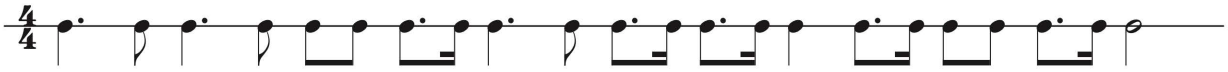

Insert barlines to create complete measure in 4/4 meter.

10.

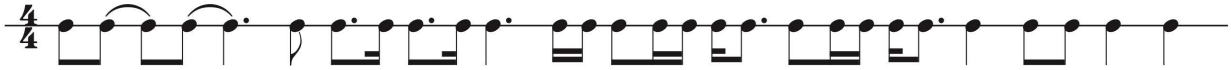

Insert barlines to create complete measures in 4/4 meter.

11.

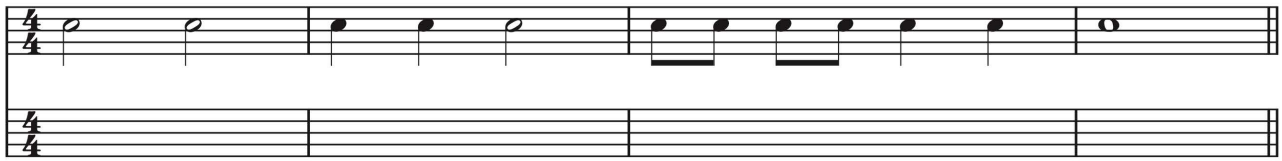

Rewrite this rhythm, using rest equivalents to replace each note.